WORKING WITH NUMBERS

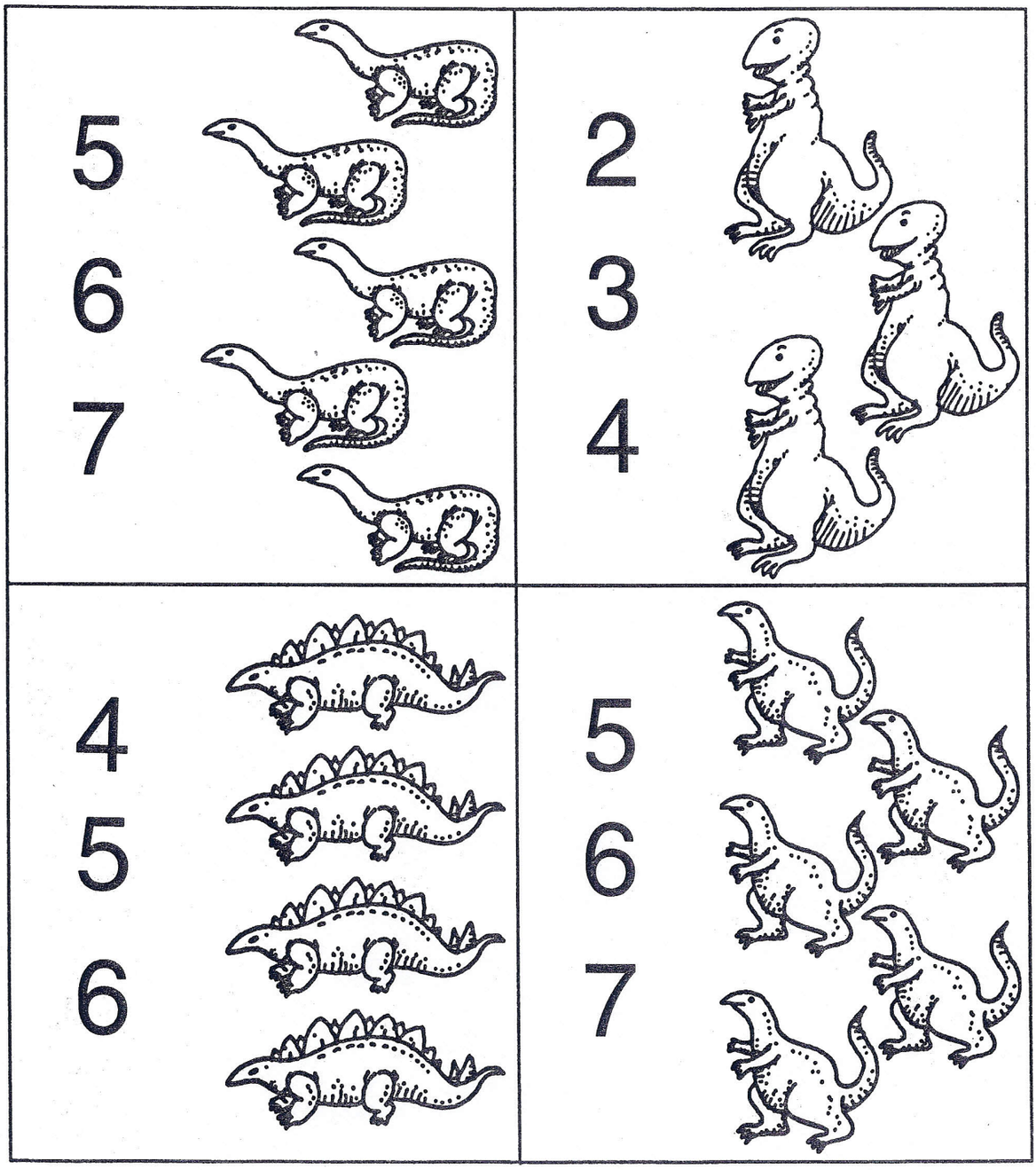

How many in each box?
Circle the correct number.

Skills: Counting